Date: _____ Name: _____

PRACTICE sketching derivatives

1. The graphs of several functions are given. Sketch the graph of each derivative.

a.

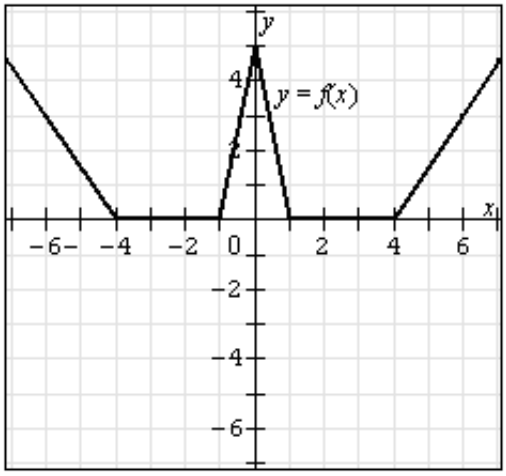

b.

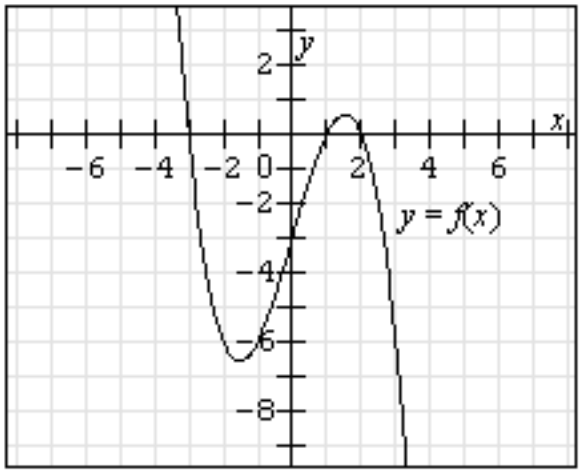

c.

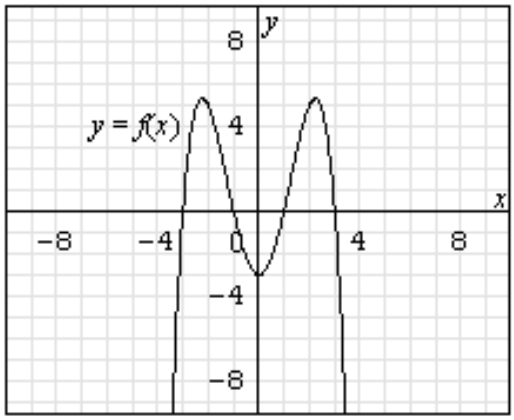

d.

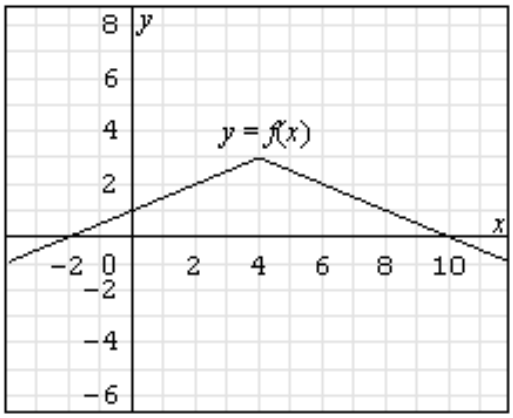

2. A function ≻ and its derivative ≻' are graphed on the same grid. Which graph is the function and which graph is the derivative? Explain how you can tell.

a.

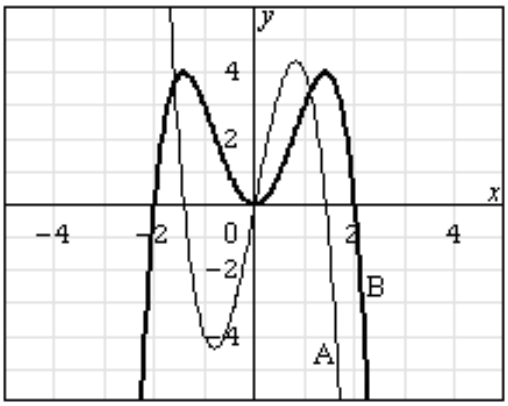

b.

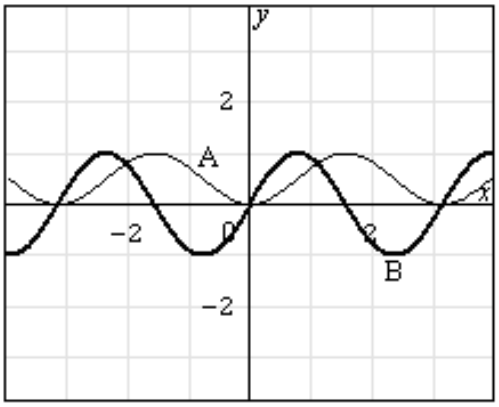